Supervisor's Sign. ..... Examinor's Sign. .....

V & C Patel English School

Assessment: 2

Date: 15-09-2017
Subject: Science

Total Marks: 50
Std.: III
Time: 1 Hr.30 min

Q-1[A] Write the correct options from the given. **(4)**

1. Which one of the following actions cannot be performed by a frog?
   (a) Move (b) Feel (c) Make food
2. Plants are _____ thing.
   (a) Living (b) Non-living (c) None of these
3. Which of the following is a climber?
   (a) Neem (b) Money plant (c) Ginger
4. Which of the following grows from small buds on a stem?
   (a) Root (b) Leaf (c) Flower
5. The seeds that we can eat are called _____.
   (a) Edible (b) Non edible (c) Both of these
6. Squirrels are _____ their food.
   (a) Lapping (b) Gnawing (c) Sucking
7. Which of the following part does a butterfly use to suck the nectar?
   (a) Teeth (b) Tongue (c) A Tube
8. Which of the following animals does not have tearing or chewing teeth?
   (a) Snake (b) Cow (c) Rabbit

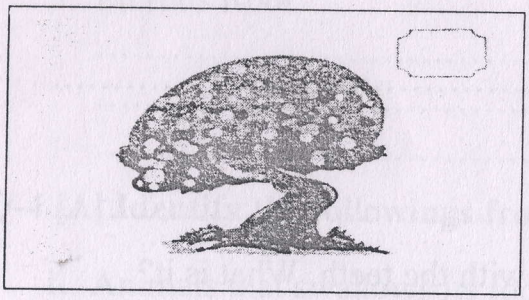

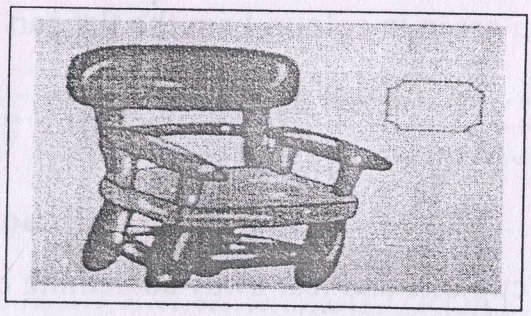

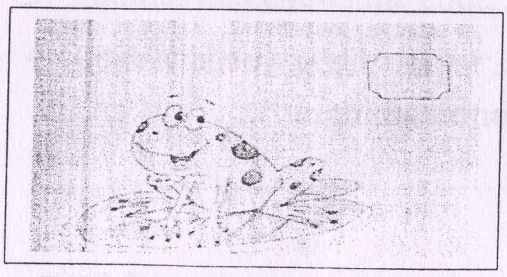

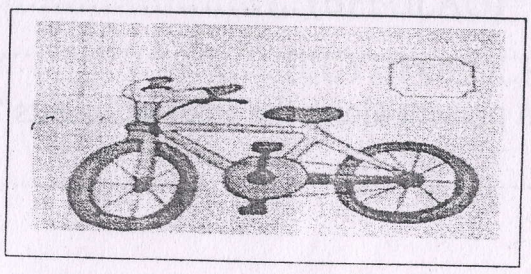

[B] Name the pictures given below. Write 'L' for living and 'N' for Non-living things. **(4)**

Q-2 [A] True or False **(3)**

1. Living things are born, they grow and die is called lifespan. ☐
2. A dog lays eggs. ☐
3. Roots of plant grow under the ground. ☐
4. Wheat has tap root. ☐
5. Domestic animals need energy-rich food. ☐
6. A rabbit is a carnivores animal. ☐

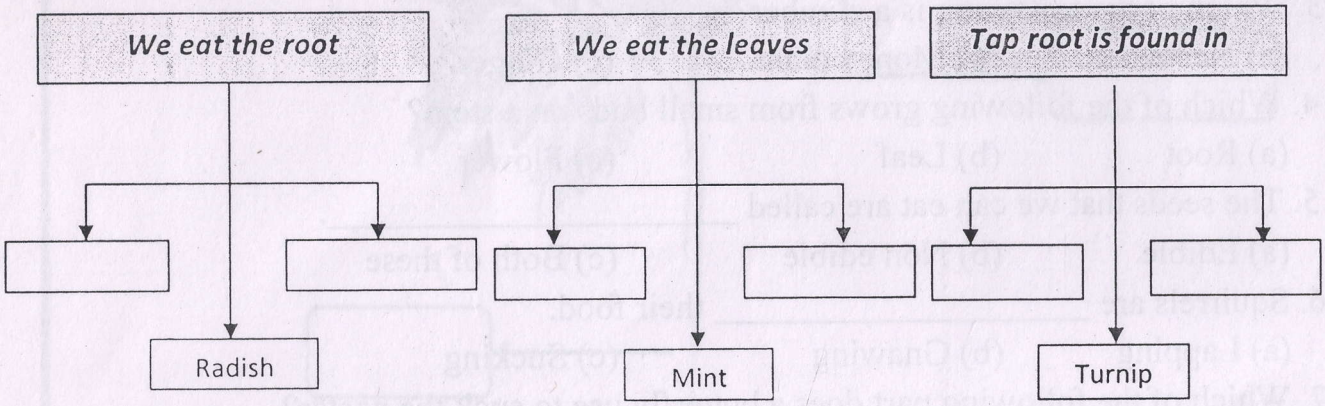

[B] Fill the right word with the help of words given in the box. **(3)**

Beetroot, Mustard, Cabbage, Carrot, Spinach, Bean

[C] One word answer. **(3)**

1. I swim with the help of my fins and tails.

   .....

2. I am green in colour. I am the flat part of a leaf.

   .....

3. I give you wool.

   .....

4. To cut, bite and tear away something bit by bit with the teeth. What is it?

   .....

5. I am the main stem of a tree.

   .....

6. I am present along the sides of insects' bodies for breathing.

   .....

Q-3 [A] Read the names and classify it in its groups. **(6)**

[Rice, Bear, Plants, Phone, Grain, Crow, Goat, Papaya, Animals, Bench, Giraffe, Apple]

SR NO	LIVING THINGS	NON-LIVING THINGS	EDIBLE SEEDS	NON-EDIBLE SEEDS	HERBIVORES ANIMALS	OMNIVORES ANIMALS
1						
2						

[B] Define the followings **(5)**

1. Reproduction

   .....

   .....

   .....

2. Photosynthesis

   .....

   .....

   .....

3. Food Chain

   .....

   .....

   .....

4. Carnivores

   .....

   .....

   .....

5. Fibrous Root

   .....

   .....

   .....

Q-4 [A] Identify the followings from the clue. **(2)**

1. Animals that swallows its food whole. ..... (LIZRDA)
2. Development of new plant from seed .....(NOITANIMREG)
3. Animal that chews the cud..... (BFFULAO)
4. Leaves have a green colour substance.....(LLYHPOROLHC)

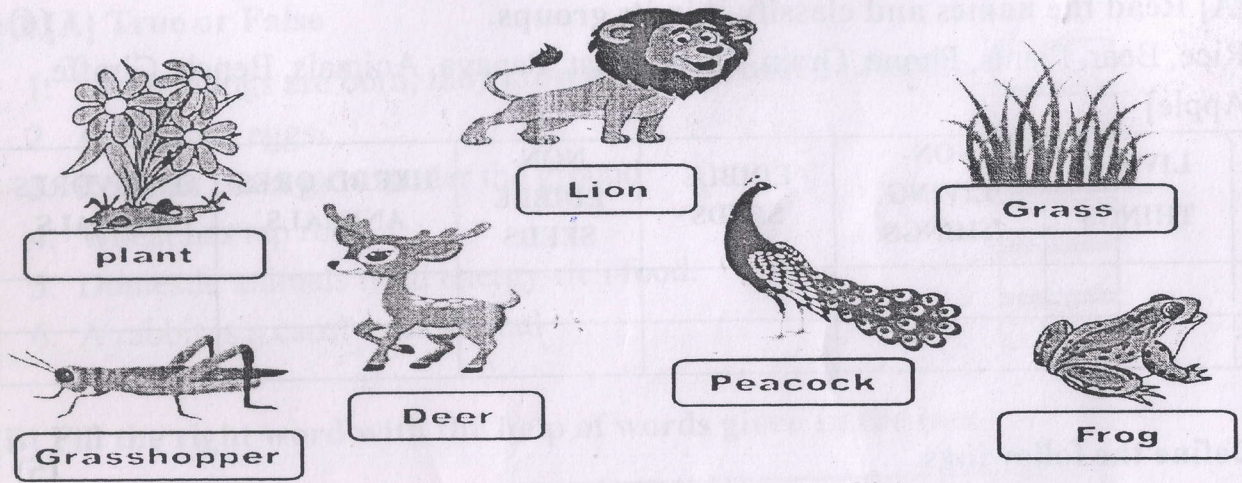

[B] Make food chains from the following animals and plants given below **(2)**

1. Food Chain 1 :

2. Food Chain 2 :

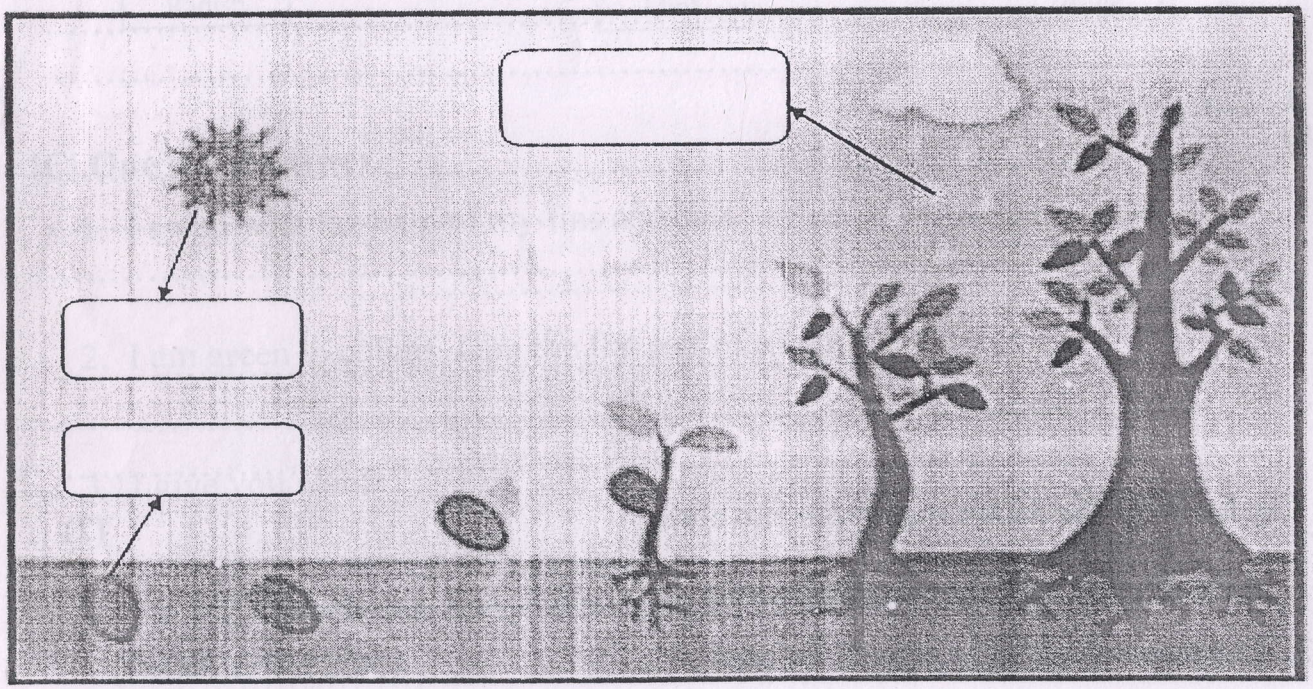

[C] Fill the boxes given and give the answer from below picture. **(5)**

1. Which process occurs in this picture?

   .....

2. Does growing of plant is good or bad?

   .....

Q-5 [A] Answer the followings **(10)**

1. Give the difference between tap root and fibrous root.

Sr. No	Tap Root	Fibrous Root
1		
2		

2. Write any two functions of a root.

.....

.....

.....

.....

.....

3. Why leaves are called the 'food factory' of plant?

.....

.....

.....

.....

.....

4. How are the following animals useful to us?

A) Hen

.....

B) Sheep

.....

C) Dogs

.....

D) Cow

.....

5. Explain the difference between how a frog and a mosquito eat their food.

.....

.....

.....

.....

.....

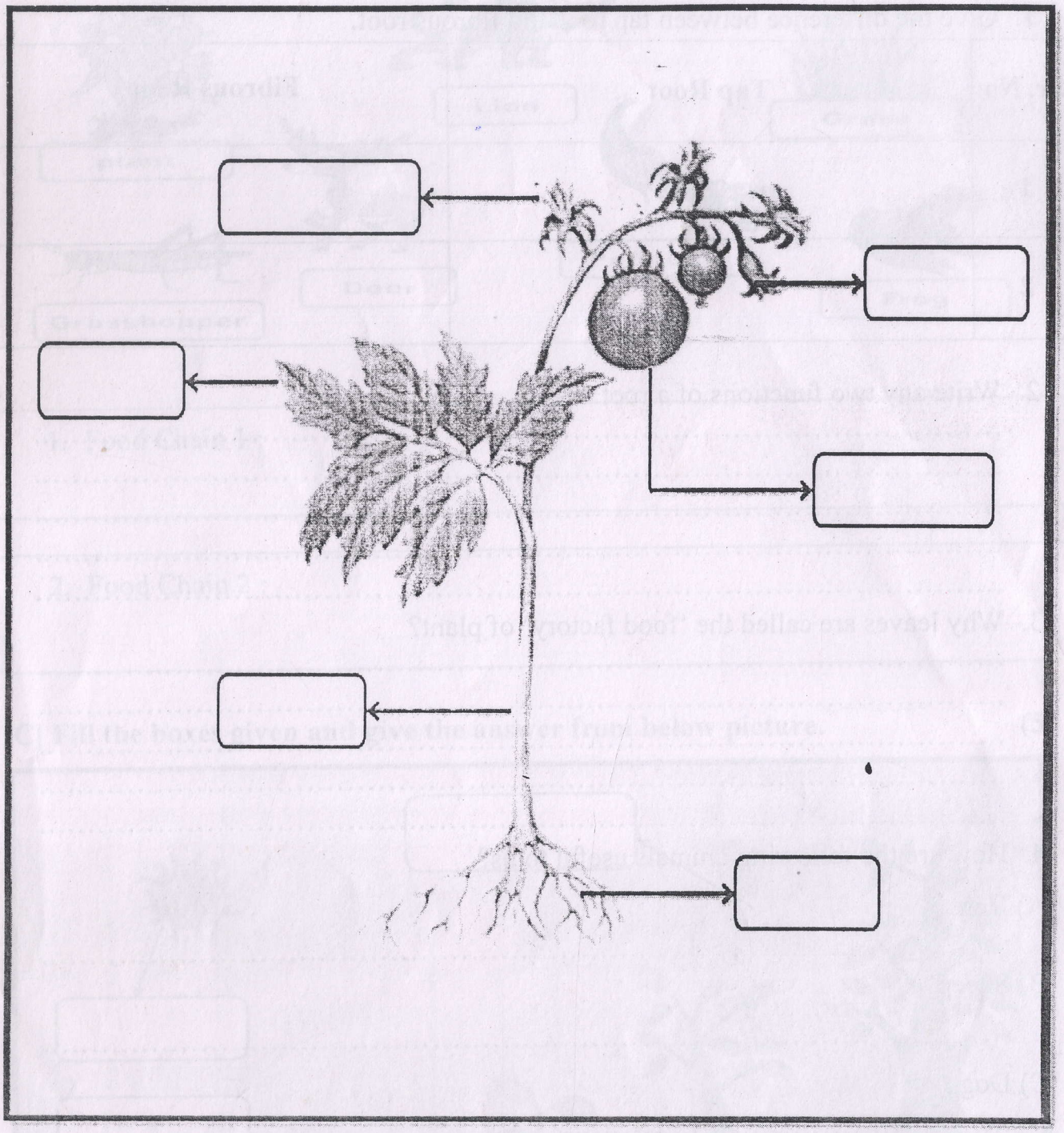

[B] Label the different parts of the plant. **(3)**